LAD OS TÆLLE EFTERÅR

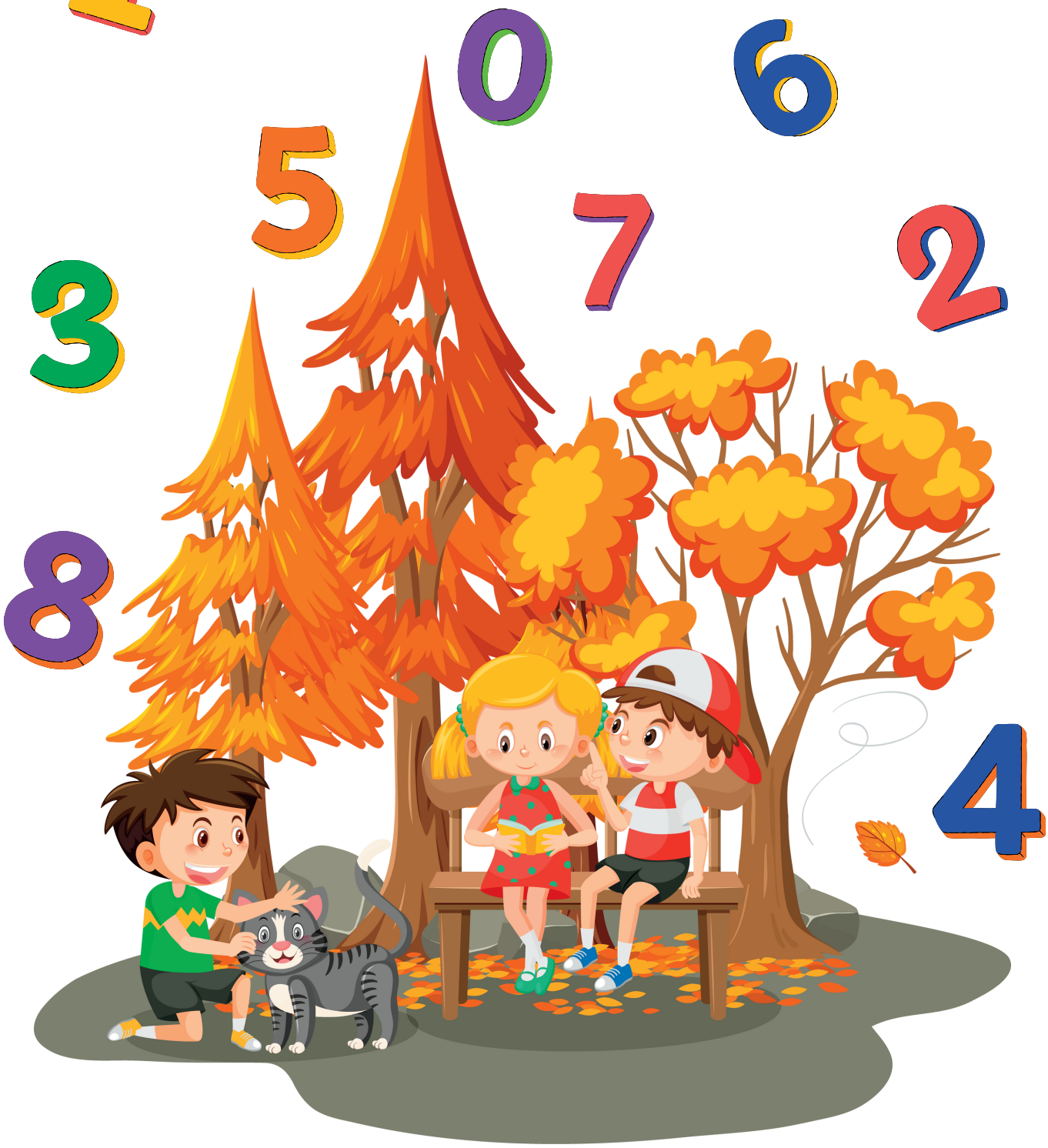

© Copyright www.teigo.dk

TÆL DE FORSKELLIGE EFTERÅRSSYMBOLER

Sæt ring om det korrekte antal nedenfor.

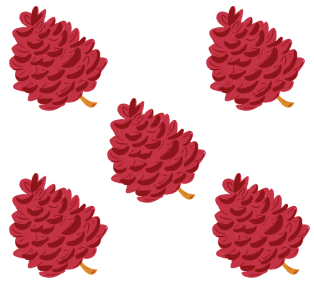

4 / 5 / 3

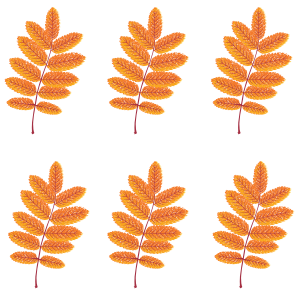

5 / 7 / 6

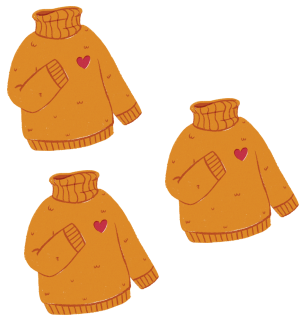

3 / 4 / 6

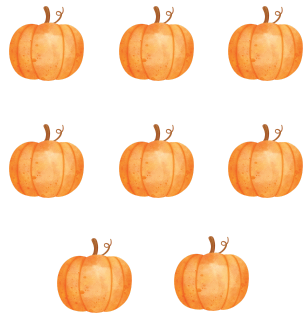

5 / 8 / 7

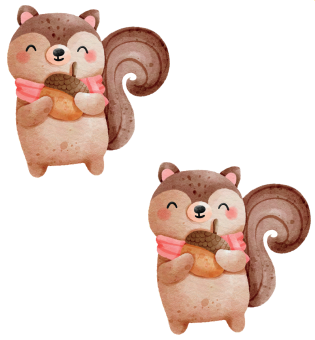

2 / 4 / 3

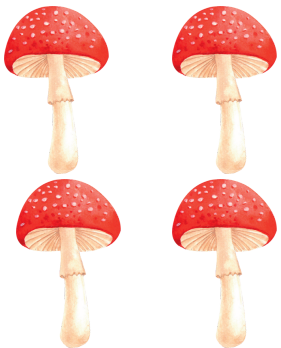

3 / 2 / 4

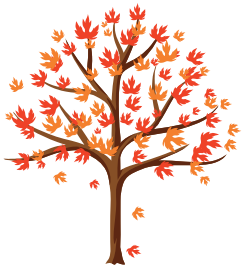

2 / 1 / 7

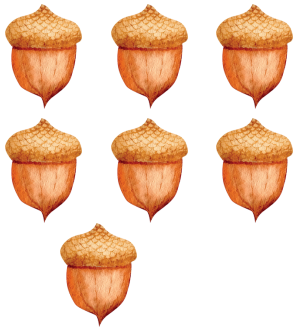

7 / 6 / 4

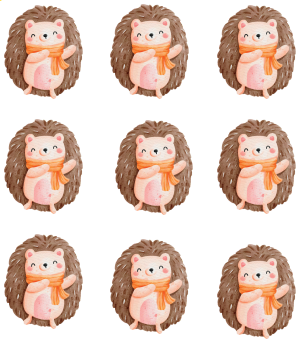

9 / 5 / 7

© Copyright www.teigo.dk

TÆL DE FORSKELLIGE EFTERÅRSSYMBOLER

Tæl efterårsdyrerne og skriv det korrekte antal i højre side.

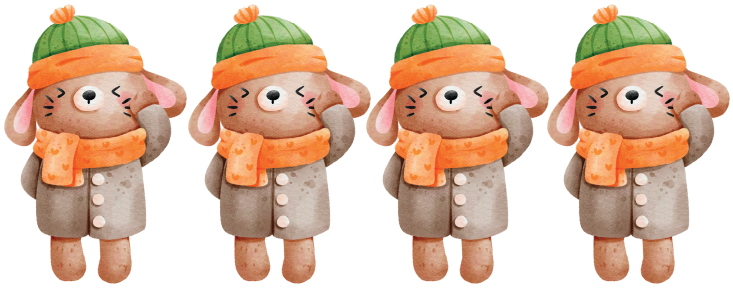	
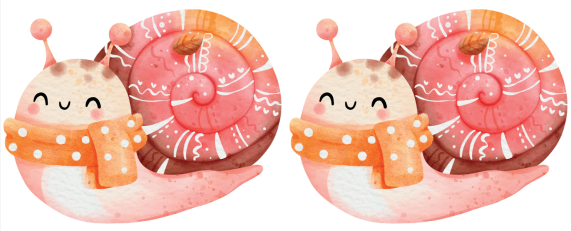	
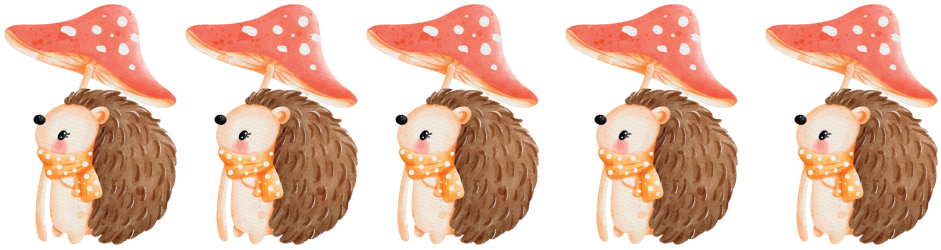	
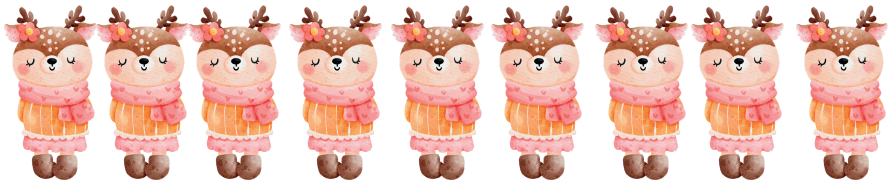	

© Copyright www.teigo.dk

TÆL OG FARVELÆG

Tæl nedenstående symboler og farvelæg det korrekte antal.

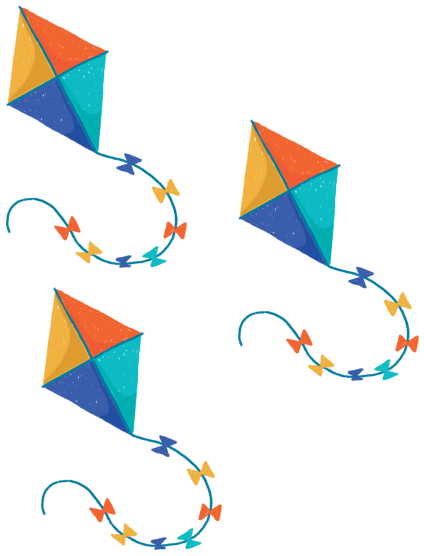	3 4 5	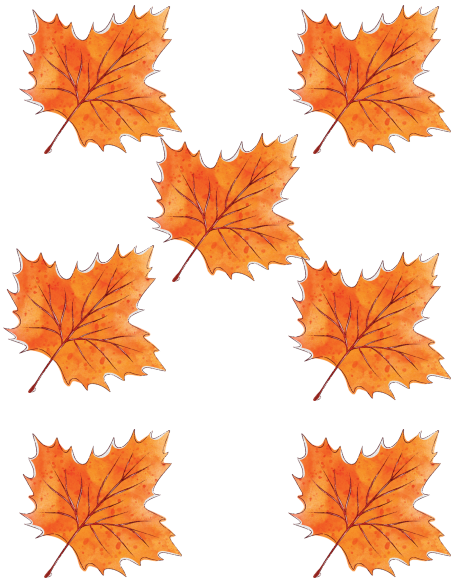	6 7 8
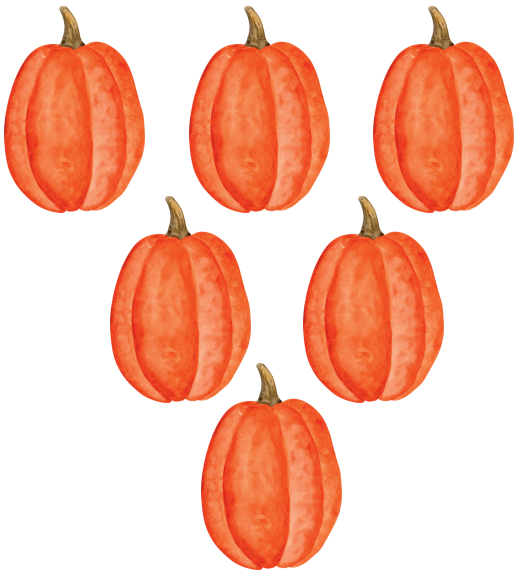	4 5 6	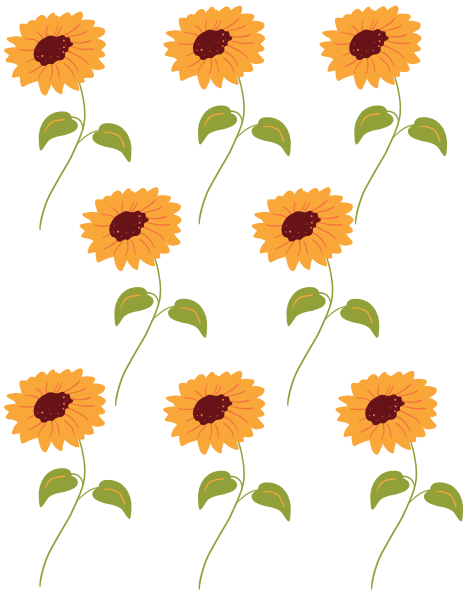	7 8 9
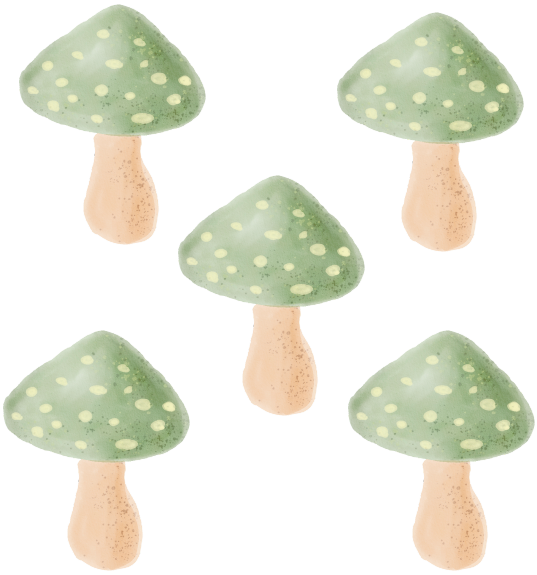	5 6 7	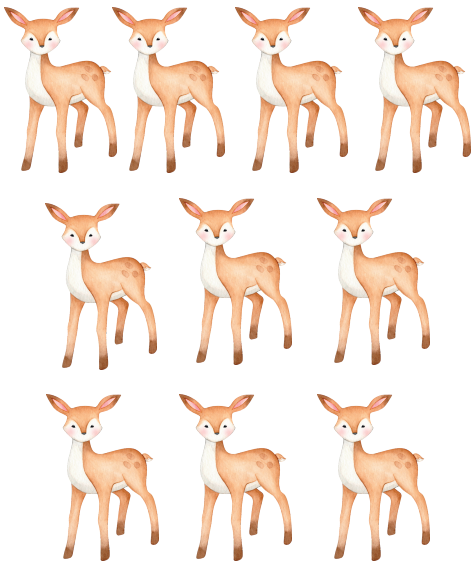	8 9 10

© Copyright www.teigo.dk

FARVELÆG EFTER NUMRE

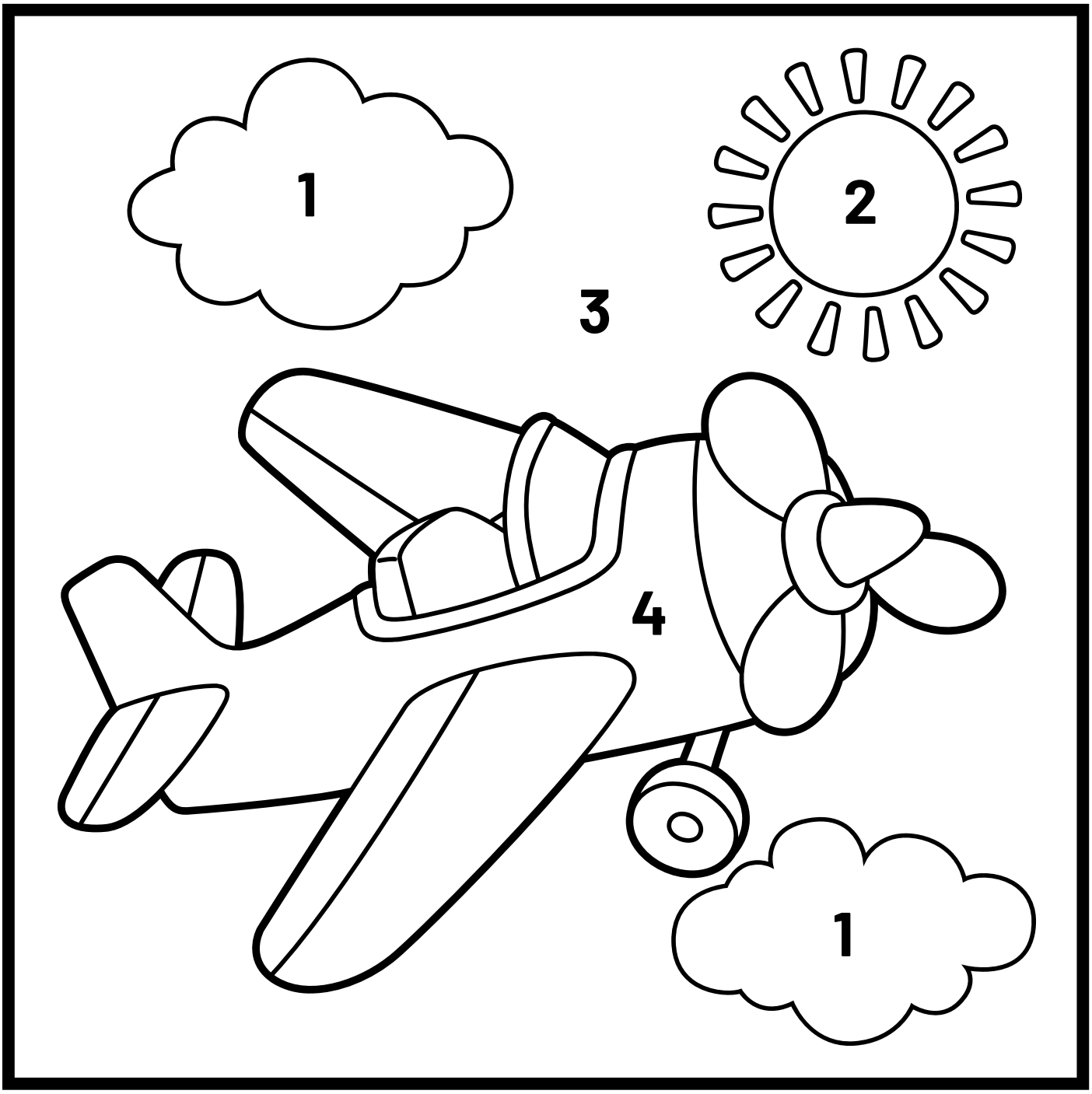

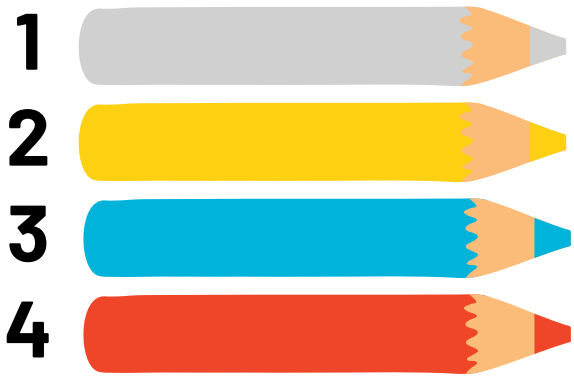

Brug ledetrådene nedenfor til at farvelægge billedet.

© Copyright www.teigo.dk

LAD OS REGNE

Se om du kan løse regnestykkerne ved at tælle dyerne.

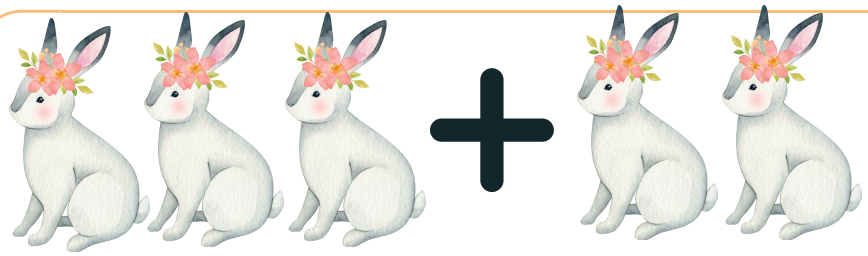

+ = ...

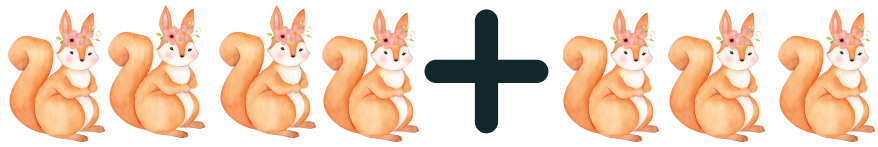

+ = ...

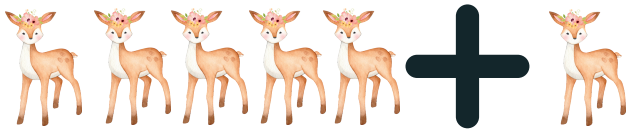

+ = ...

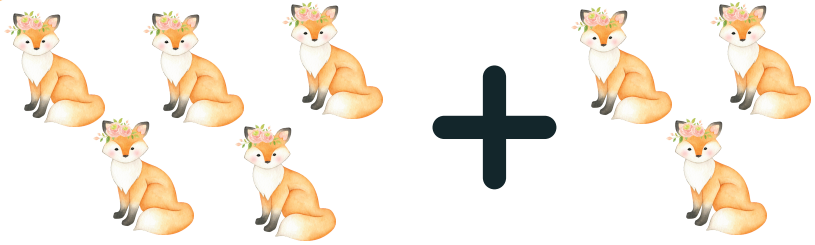

+ = ...

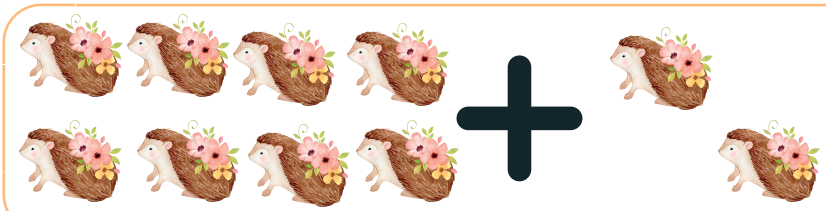

+ = ...

© Copyright www.teigo.dk

ØVELSE GØR MESTER

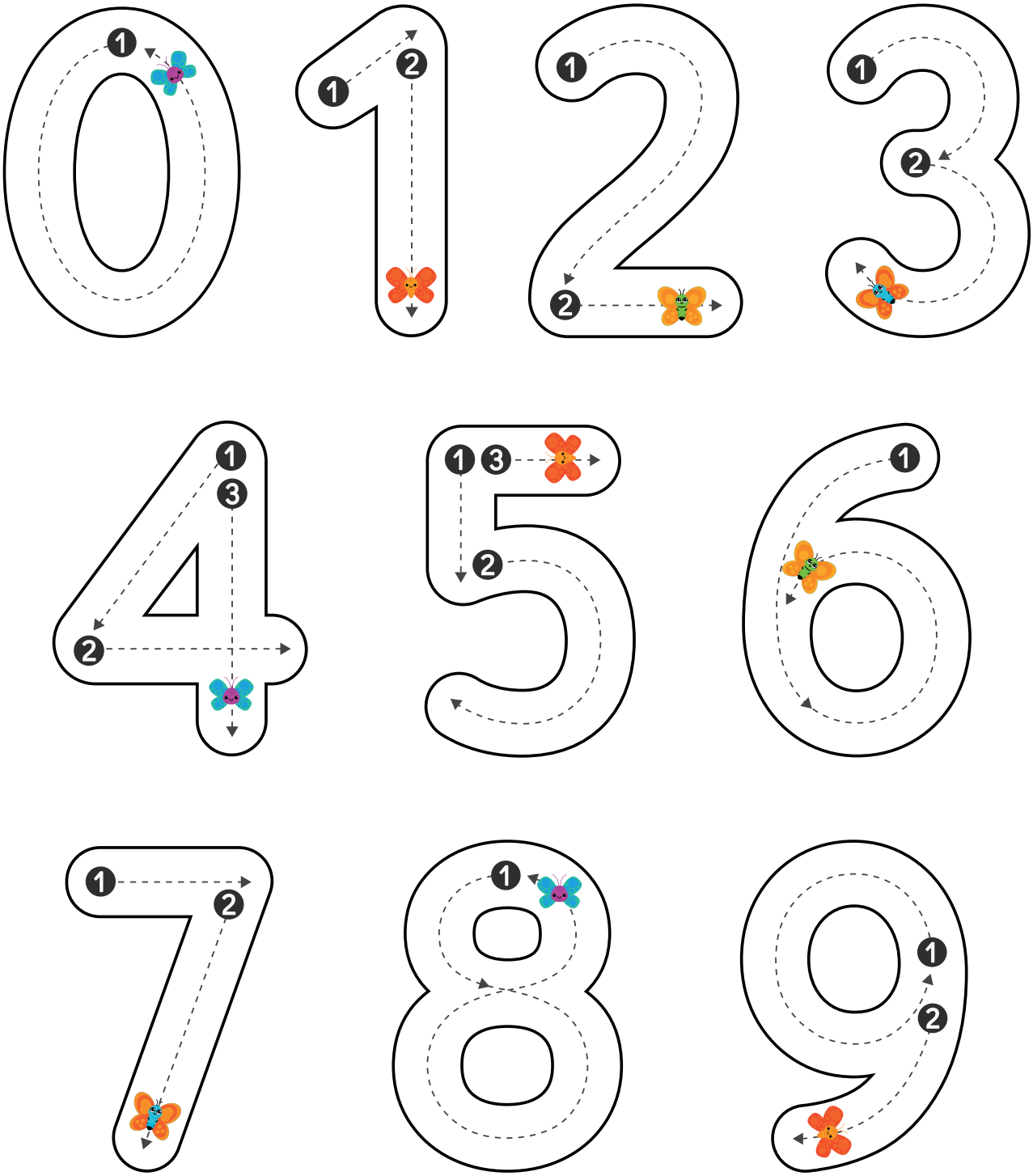

Øv dig i at skrive tallene ved at følge sommerfuglene rundt på deres flyvetur.

© Copyright www.teigo.dk

KAN DU TÆLLE INSEKTER

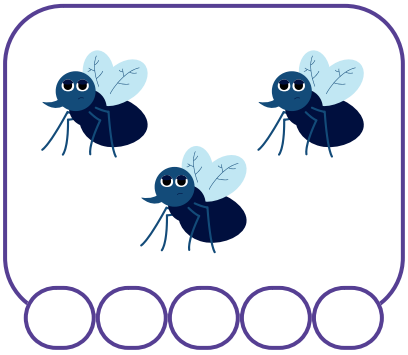

Kan du tælle insekterne nedenfor og derefter farvelægge det korrekte antal prikker.

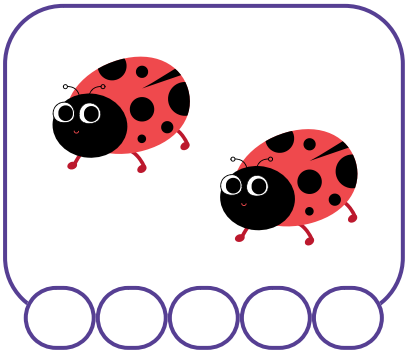

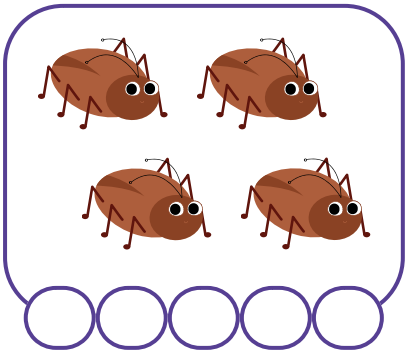

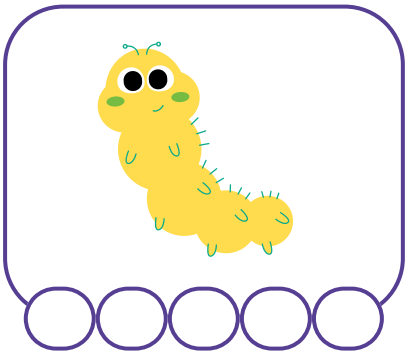

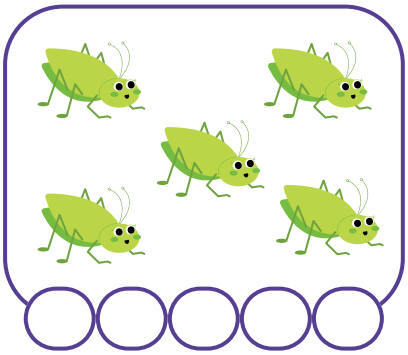

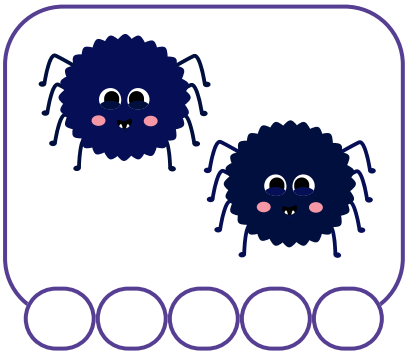

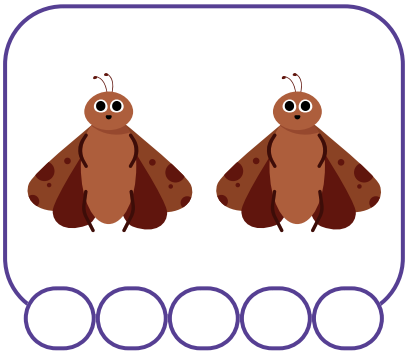

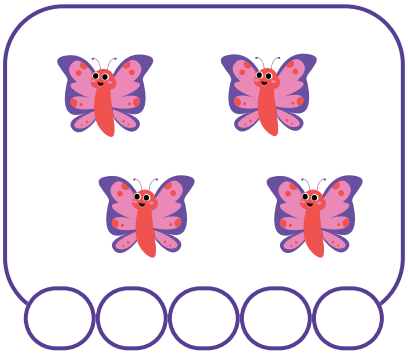

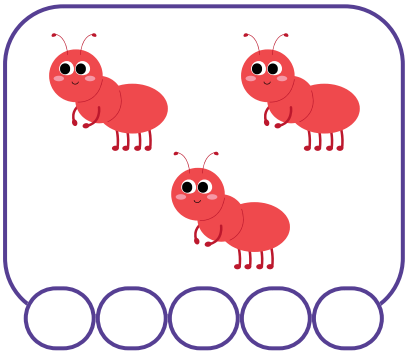

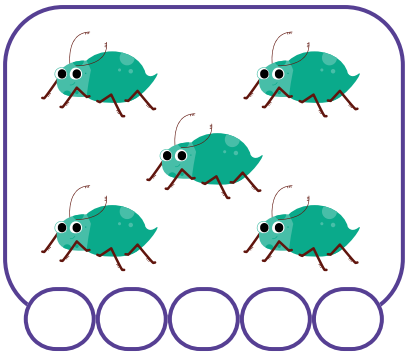

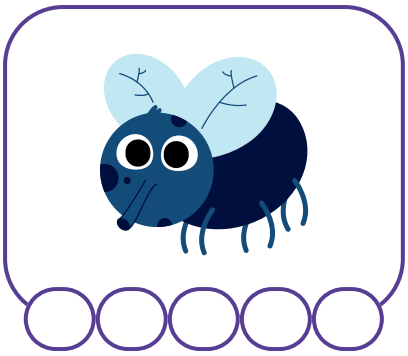

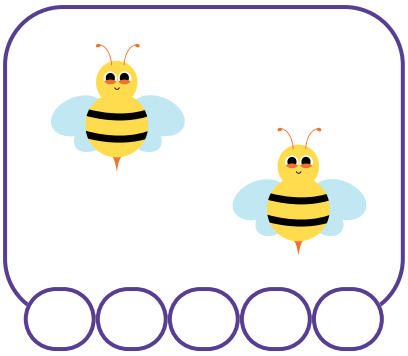

© Copyright www.teigo.dk

TÆL OG SKRIV

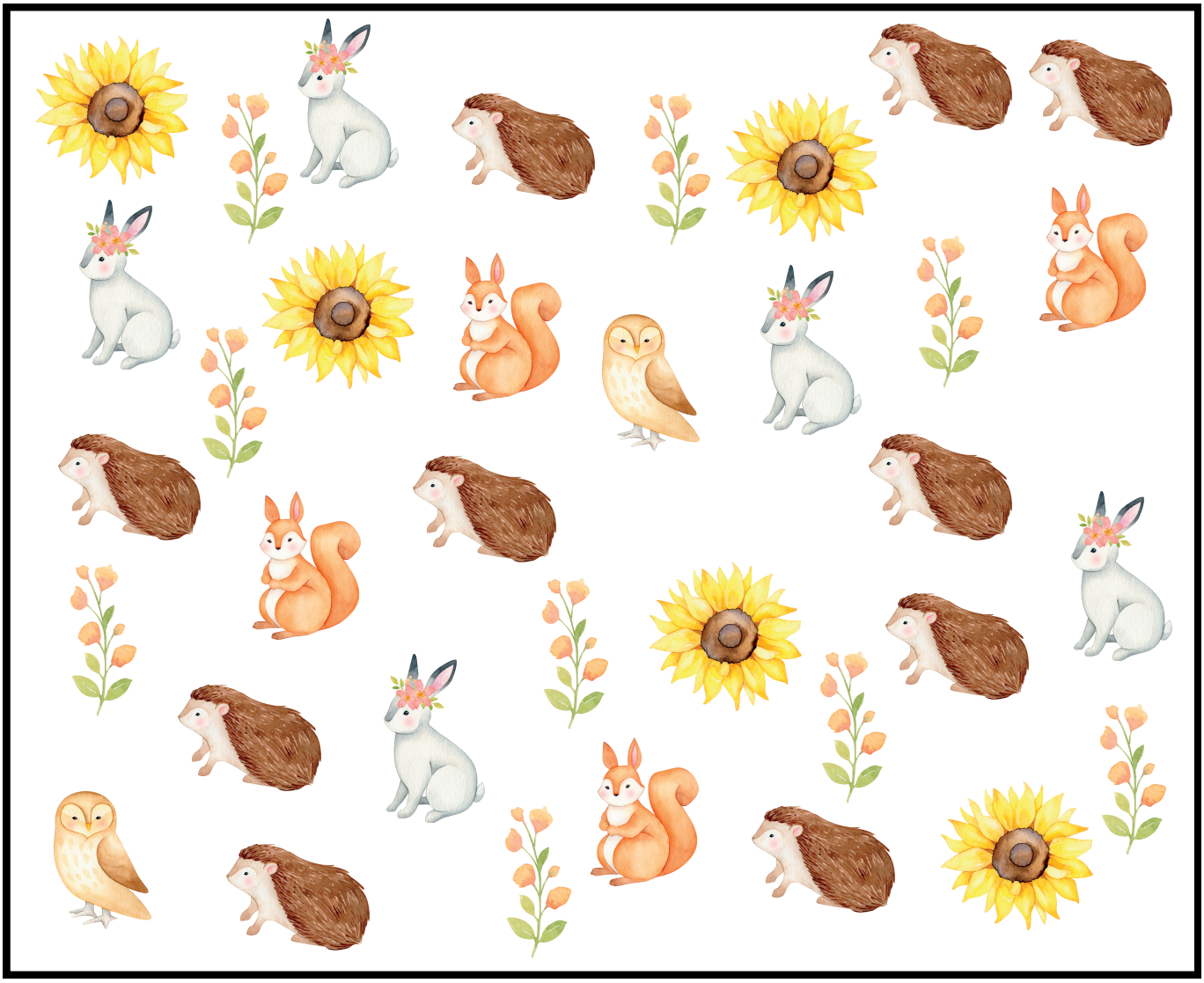

Hvor mange af hver ting kan du finde i firkanten. Skriv det korrekte antal ved hver ting nedenfor.

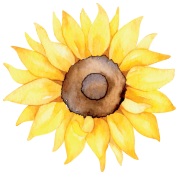 _____

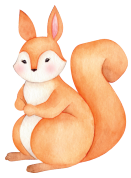 _____

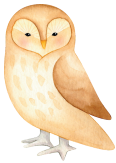 _____

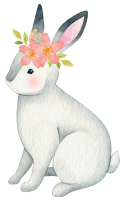 _____

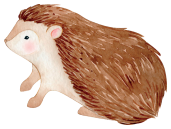 _____

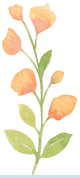 _____

© Copyright www.teigo.dk

FIND NUMRENE

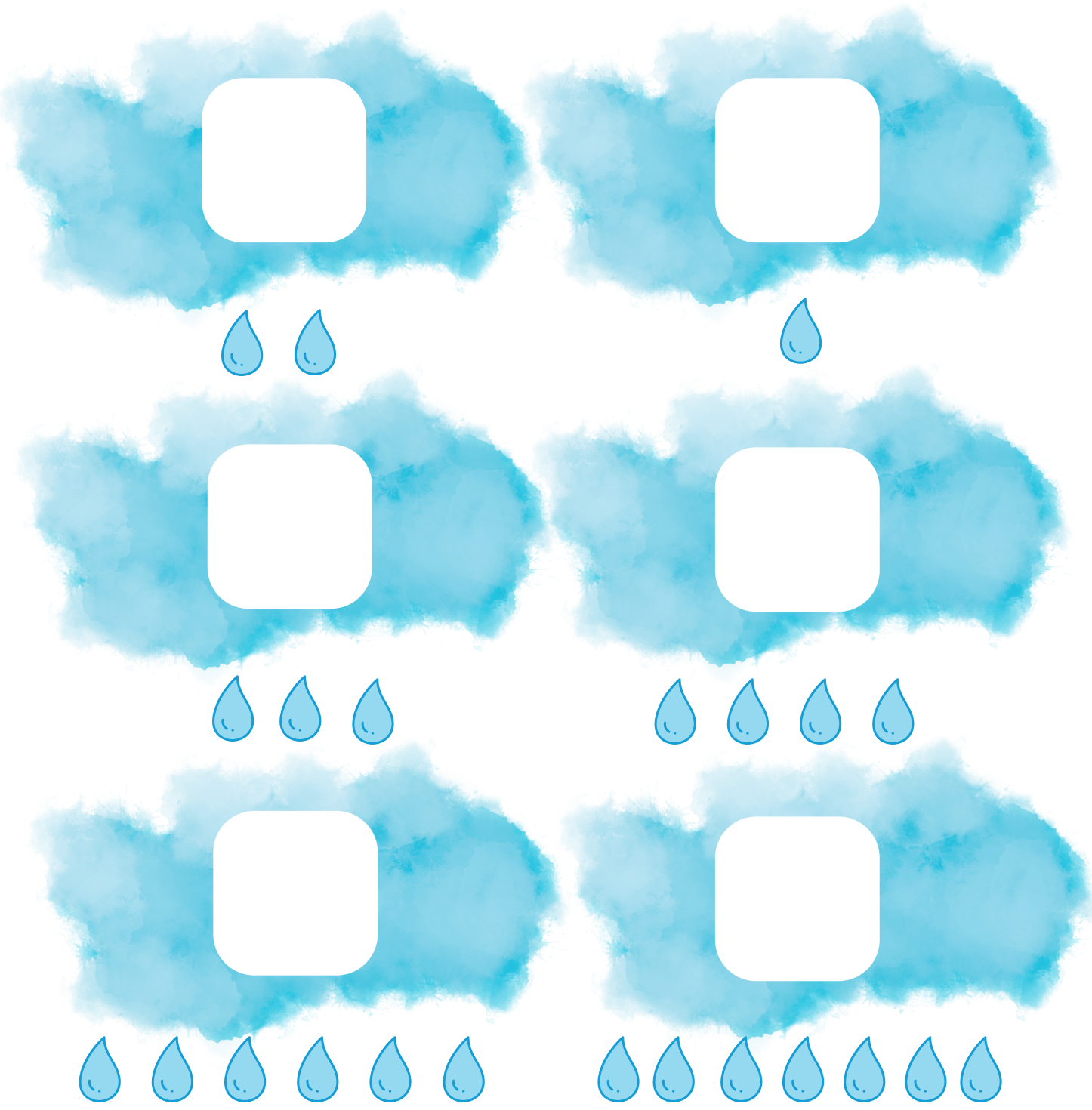

Tæl regndråberne og notér antallet i skyen.

© Copyright www.teigo.dk

1 TIL 20

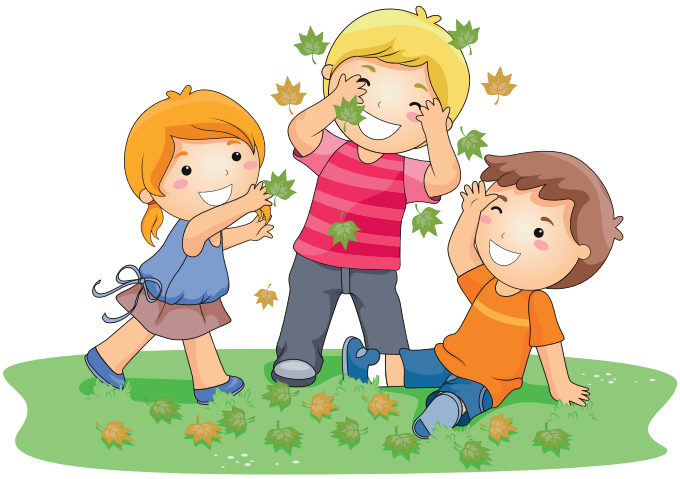

Øv dig på at skrive numrene fra 1 til 20.

LÆS TALLENE

1	2	3	4	5	6	7	8	9	10
11	12	13	14	15	16	17	18	19	20

FØLG TALLENE

1	2	3	4	5	6	7	8	9	10
11	12	13	14	15	16	17	18	19	20

SKRIV TALLENE

© Copyright www.teigo.dk